



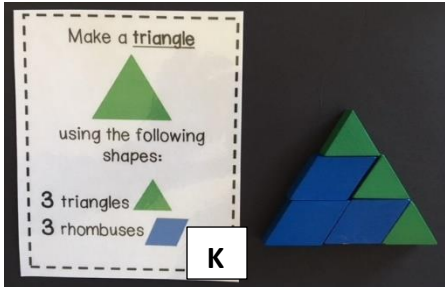

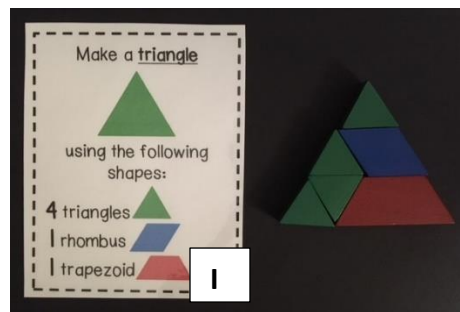


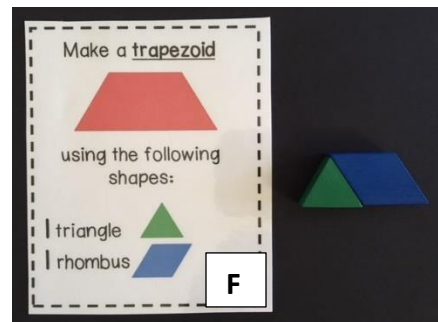








## Pattern Block Task Cards Answer Key A-O



# Pattern Block Task Cards (P-Z2)


Make a hexagon



using the following shapes:


6 rhombuses

7 hexagons




**P**

Make a triangle




using 7 pattern blocks




**Q**

Make a hexagon




using 4 pattern blocks




**R**

Make a hexagon




using 6 pattern blocks




**S**

Make a trapezoid




using 2 pattern blocks




**T**

Make a triangle




using 8 pattern blocks




**U**

Make a triangle




using 4 pattern blocks




**V**

Make a hexagon




using 7 pattern blocks




**W**

Make a trapezoid




using 3 pattern blocks




**X**

Make a hexagon




using 3 pattern blocks




**Y**

Make a triangle




using 6 pattern blocks




**Z**

Make a hexagon




using 2 pattern blocks




**Z1**

Make a trapezoid



using 3 pattern blocks



**Z2**